Comparing capacities

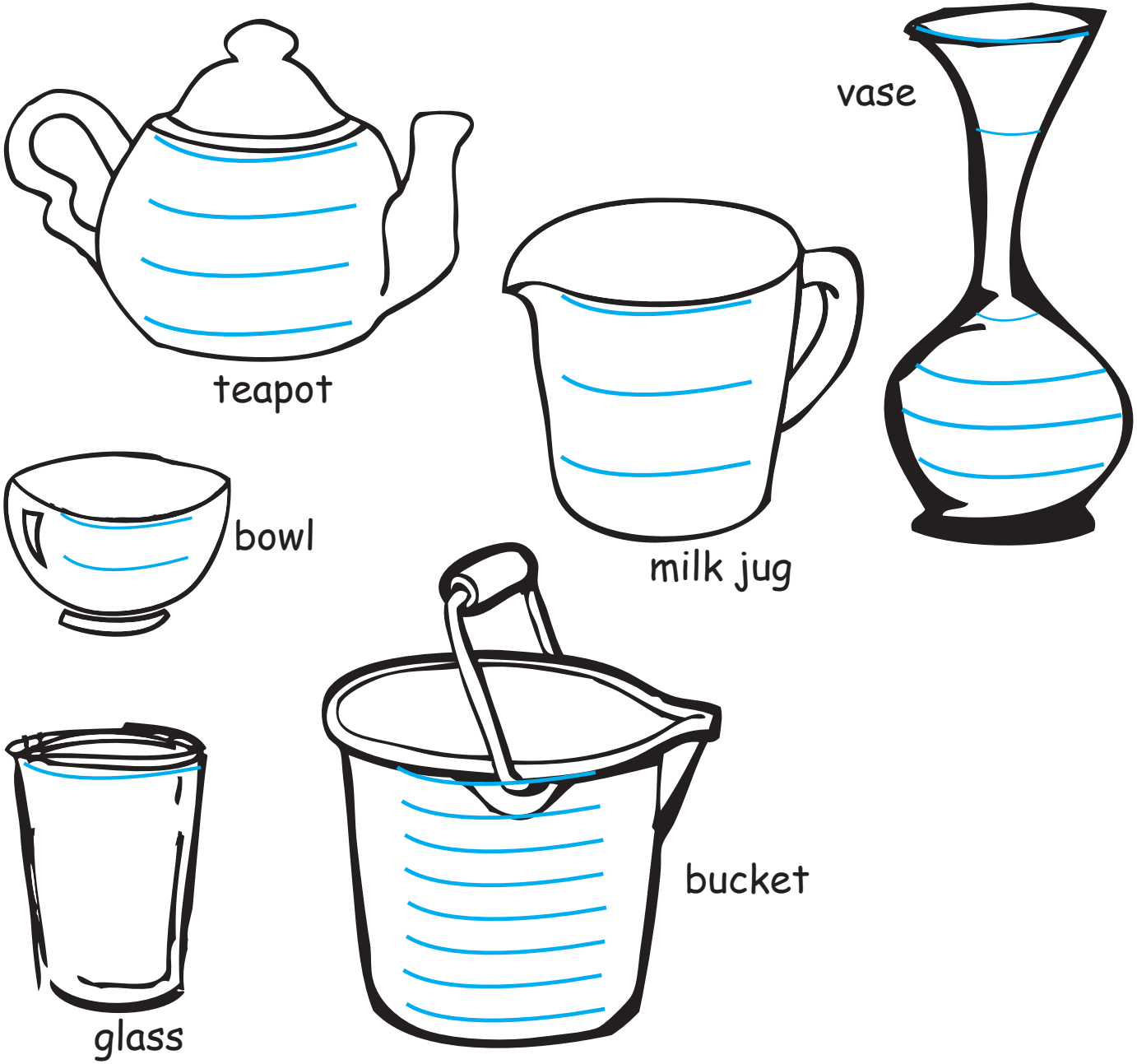

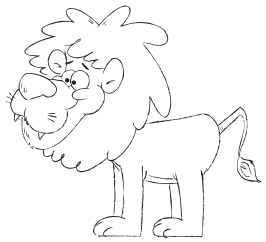

Draw a line from each container to show many cupfuls it holds.

Write the containers in order from the least capacity to the greatest capacity.

4 cupfuls

6 cupfuls

8 cupfuls

2 cupfuls

1 cupful

3 cupfuls

Copyright © Hamilton Trust who give permission for this to be copied for teaching purposes within one class only.

More or less than a litre

Write **more** under a container if you think it holds more than a litre, and **less** if you think it holds less than a litre.

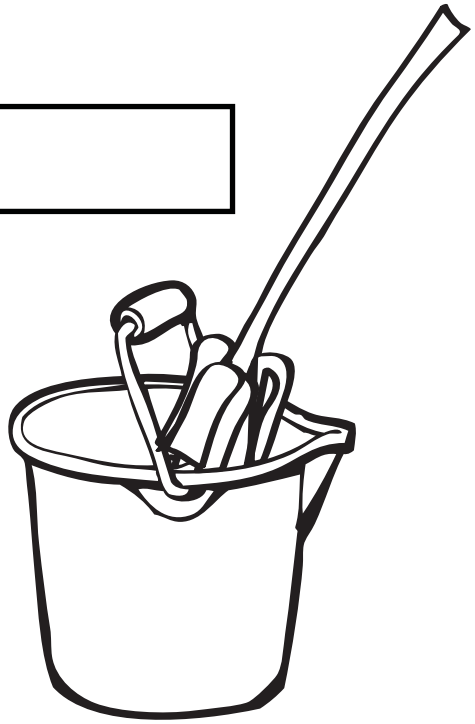

bucket

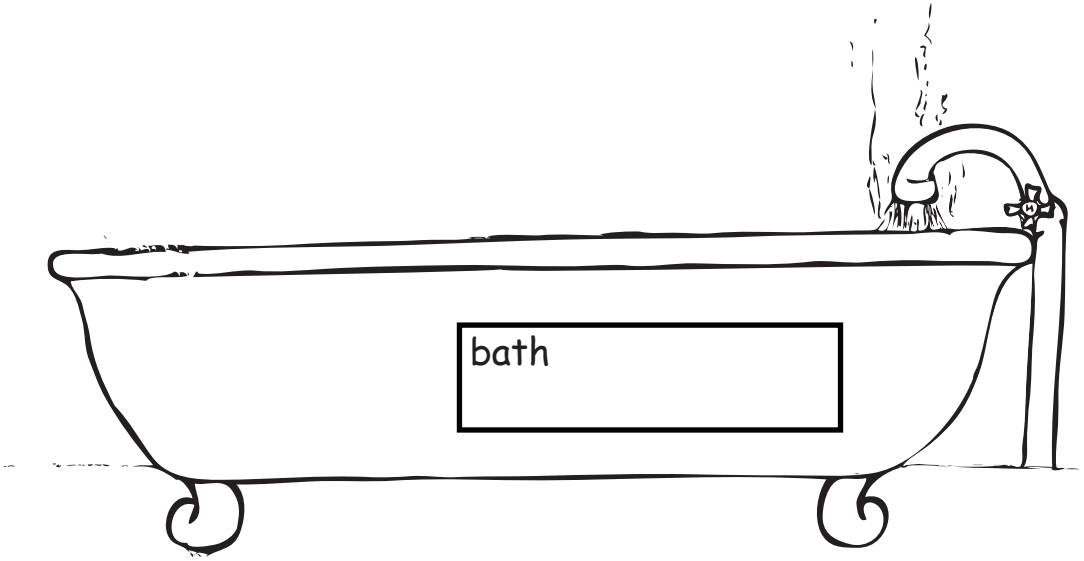

bath

yoghurt container

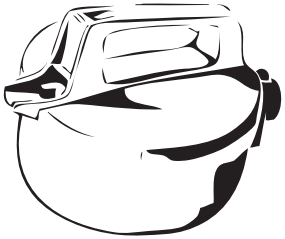

kettle

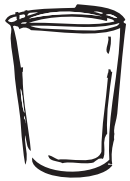

glass

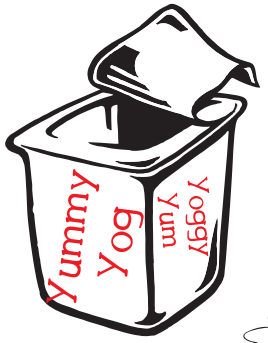

mug

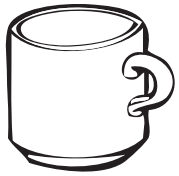

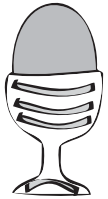

egg cup

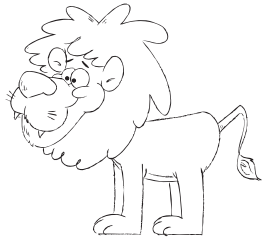

Copyright © Hamilton Trust who give permission for this to be copied for teaching purposes within one class only.